Downloaded from www.gate2015online.in

Q. No. 1 – 25 Carry One Mark Each

1. Let G=(V, E) be a graph. Define $\xi(G) = \sum_d i_d \times d$, where i_d is the number of vertices of degree d in G. If S and T are two different trees with $\xi(S) = \xi(T)$, then

(A) $|S| = 2|T|$ (B) $|S| = |T| - 1$ (C) $|S| = |T|$ (D) $|S| = |T| + 1$

2. Newton-Raphson method is used to compute a root of the equation $x^2 - 13 = 0$ with 3.5 as the initial value. The approximation after one iteration is

(A) 3.575 (B) 3.676 (C) 3.667 (D) 3.607

3. What is the possible number of reflexive relations on a set of 5 elements?

(A) 2^{10} (B) 2^{15} (C) 2^{20} (D) 2^{25}

4. Consider the set S = {1, ω, ω^2}, where ω and ω^2 are cube roots of unity. If * denotes the multiplication operation, the structure (S, *) forms

(A) A group (B) A ring

(C) An integral domain (D) A field

5. What is the value of $\lim_{n\to\infty}\left(1-\frac{1}{n}\right)^{2n}$?

(A) 0 (B) e^{-2} (C) $e^{-1/2}$ (D) 1

6. The minterm expansion of $f(P, Q, R) = PQ + Q\overline{R} + P\overline{R}$ is

(A) $m_2 + m_4 + m_6 + m_7$ (B) $m_0 + m_1 + m_3 + m_5$

(C) $m_0 + m_1 + m_6 + m_7$ (D) $m_2 + m_3 + m_4 + m_5$

7. A main memory unit with a capacity of 4 megabytes is built using 1M×1-bit DRAM chips. Each DRAM chip has 1K rows of cells with 1K cells in each row. The time taken for a single refresh operation is 100 nanoseconds. The time required to perform one refresh operation on all the cells in the memory unit is

(A) 100 nanoseconds (B) $100*2^{10}$ nanoseconds

(C) $100*2^{20}$ nanoseconds (D) $3200*2^{20}$ nanoseconds

8. P is a 16-bit signed integer. The 2's complement representation of P is $(F87B)_{16}$. The 2's complement representation of 8*P is

(A) $(C3D8)_{16}$ (B) $(187B)_{16}$ (C) $(F878)_{16}$ (D) $(987B)_{16}$

© All rights reserved by Gateforum Educational Services Pvt. Ltd. No part of this booklet may be reproduced or utilized in any form without the written permission. Discuss this question paper at www.gatementor.com.

9.

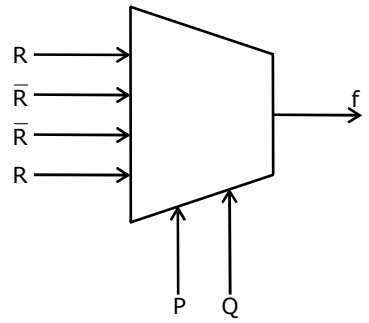

The Boolean expression for the output f of the multiplexer shown below is

(A) $\overline{P \oplus Q \oplus R}$

(B) $P \oplus Q \oplus R$

(C) $P + Q + R$

(D) $\overline{P + Q + R}$

10. In a binary tree with n nodes, every node has an odd number of descendants. Every node is considered to be its own descendant. What is the number of nodes in the tree that have exactly one child?

(A) 0 (B) 1 (C) $(n-1)/2$ (D) n-1

11. What does the following program print?

```
#include < stdio.h >
void f(int * p, int * g){
        p = q;
        * p = 2;
}
int i = 0, j = 1;
int main ( ){
        f(&i, & j);
        printf("%d %d \n", i, j);
        return 0;
}
```

(A) 2 2 (B) 2 1 (C) 0 1 (D) 0 2

12. Two alternative packages A and B are available for processing a database having 10^k records. Package A requires $0.0001n^2$ time units and package B requires $10n\log_{10}n$ time units to process n records. What is the smallest value of k for which package B will be preferred over A?

(A) 12 (B) 10 (C) 6 (D) 5

13. Which data structure in a compiler is used for managing information about variables and their attributes?

(A) Abstract syntax tree (B) Symbol table

(C) Semantic stack (D) Parse table

© All rights reserved by Gateforum Educational Services Pvt. Ltd. No part of this booklet may be reproduced or utilized in any form without the written permission. Discuss this question paper at www.gatementor.com.

14. Which languages necessarily need heap allocation in the runtime environment?

(A) Those that support recursion
(B) Those that use dynamic scoping
(C) Those that allow dynamic data structures
(D) Those that use global variables

15. One of the header fields in an IP datagram is the Time to Live (TTL) field. Which of the following statements best explains the need for this field?

(A) It can be used to prioritize packets
(B) It can be used to reduce delays
(C) It can be used to optimize throughput
(D) It can be used to prevent packet looping

16. Which one of the following is not a client server application?

(A) Internet chat
(B) Web browsing
(C) E-mail
(D) Ping

17. Let L1 be a recursive language. Let L2 and L3 be languages that are recursively enumerable but not recursive. Which of the following statements is not necessarily true?

(A) L2 – L1 is recursively enumerable
(B) L1 – L3 is recursively enumerable
(C) L2 ∩ L1 is recursively enumerable
(D) L2 ∪ L1 is recursively enumerable

GATEFORUM Engineering Success

18. Consider a B^+-tree in which the maximum number of keys in a node is 5. What is the minimum number of keys in any non-root node?

(A) 1
(B) 2
(C) 3
(D) 4

19. A relational schema for a train reservation database is given below

Passenger (pid, pname, age)
Reservation (pid, cass, tid)

Table : Passenger

pid	'pname	Age
0	'Sachin'	65
1	'Rahul'	66
2	'Sourav'	67
3	'Anil'	69

Table : Reservation

pid	class	tid
0	'AC'	8200
1	'AC'	8201
2	'SC'	8201
5	'AC'	8203
1	'SC'	8204
3	'AC'	8202

© All rights reserved by Gateforum Educational Services Pvt. Ltd. No part of this booklet may be reproduced or utilized in any form without the written permission. Discuss this question paper at www.gatementor.com.

What pids are returned by the following SQL query for the above instance of the tables?

```
SELECT   pid
FROM     Reservation
WHERE    class = 'AC'  AND
         EXISTS  (SELECT  *
                  FROM Passenger
                  WHERE  age > 65  AND
                  Passenger.pid = Reservation.pid)
```

(A) 1, 0 (B) 1, 2 (C) 1, 3 (D) 1, 5

20. Which of the following concurrency control protocols ensure both conflict serializability and freedom from deadlock?

I. 2-phase locking

II. Time-stamp ordering

(A) I only (B) II only

(C) Both I and II (D) Neither I nor II

21.

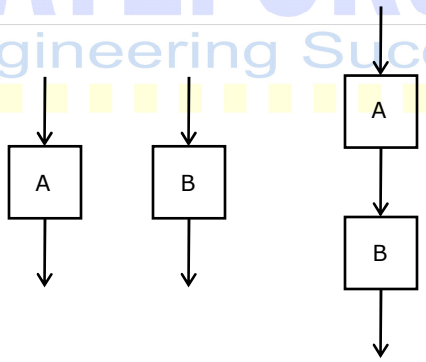

The cyclomatic complexity of each of the modules A and B shown below is 10. What is the cyclomatic complexity of the sequential integration shown on the right hand side?

(A) 19 (B) 21 (C) 20 (D) 10

22. What is the appropriate pairing of items in the two columns listing various activities encountered in a software life cycle?

P. Requirements Capture	1. Module Development and Integration
Q. Design	2. Domain Analysis
R. Implementation	3. Structural and Behavioral Modeling
S. Maintenance	4. Performance Tuning

(A) P-3, Q-2,R-4,S-1 (B) P-2, Q-3,R-1,S-4

(C) P-3, Q-2,R-1,S-4 (D) P-2, Q-3,R-4,S-1

© All rights reserved by Gateforum Educational Services Pvt. Ltd. No part of this booklet may be reproduced or utilized in any form without the written permission. Discuss this question paper at www.gatementor.com.

23. Consider the methods used by processes P1 and P2 for accessing their critical sections whenever needed, as given below. The initial values of shared boolean variables S1 and S2 are randomly assigned.

Method used by PI	Method used by P2
while (S1 = = S2) ; Critica1 Section S1 = S2;	while (S1 != S2) ; Critica1 Section S2 = not (S1);

Which one of the following statements describes the properties achieved?

(A) Mutual exclusion but not progress

(B) Progress but not mutual exclusion

(C) Neither mutual exclusion nor progress

(D) Both mutual exclusion and progress

24. A system uses FIFO policy for page replacement. It has 4 page frames with no pages loaded to begin with. The system first accesses 100 distinct pages in some order and then accesses the same 100 pages but now in the reverse order. How many page faults will occur?

(A) 196 (B) 192 (C) 197 (D) 195

25. Which of the following statements are true?

I. Shortest remaining time first scheduling may cause starvation

II. Preemptive scheduling may cause starvation

III. Round robin is better than FCFS in terms of response time

(A) I only (B) I and III only (C) II and III only (D) I, II and III

Q. No. 26 – 55 Carry Two Marks Each

26. Consider a company that assembles computers. The probability of a faulty assembly of any computer is *p.* The company therefore subjects each computer to a testing process. This testing process gives the correct result for any computer with a probability of *q.* What is the probability of a computer being declared faulty?

(A) $pq+(1-p)(1-q)$ (B) $(1-q)p$ (C) $(1-p)q$ (D) pq

27. What is the probability that divisor of 10^{99} is a multiple of 10^{96}?

(A) 1/625 (B) 4/625 (C) 12/625 (D) 16/625

28. The degree sequence of a simple graph is the sequence of the degrees of the nodes in the graph in decreasing order. Which of the following sequences can not be the degree sequence of any graph?

I. 7, 6, 5, 4, 4, 3, 2, 1 II. 6, 6, 6, 6, 3, 3, 2, 2

© All rights reserved by Gateforum Educational Services Pvt. Ltd. No part of this booklet may be reproduced or utilized in any form without the written permission. Discuss this question paper at www.gatementor.com.

III. 7, 6, 6, 4, 4, 3, 2, 2 IV. 8, 7, 7, 6, 4, 2, 1, 1

(A) I and II (B) III and IV (C) IV only (D) II and IV

29. Consider the following matrix

$$A = \begin{bmatrix} 2 & 3 \\ x & y \end{bmatrix}$$

If the eigenvalues of A are 4 and 8, then

(A) $x = 4, y = 10$ (B) $x = 5, y = 8$ (C) $x = -3, y = 9$ (D) $x = -4, y = 10$

30. Suppose the predicate F(x, y, t) is used to represent the statement that person x can fool person y at time t. which one of the statements below expresses best the meaning of the formula $\forall x \exists y \exists t(\neg F(x, y, t))$?

(A) Everyone can fool some person at some time

(B) No one can fool everyone all the time

(C) Everyone cannot fool some person all the time

(D) No one can fool some person at some time

31.

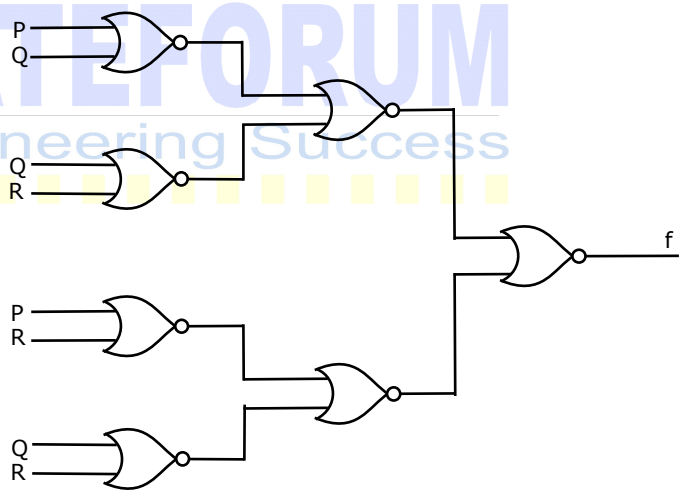

What is the Boolean expression for the output f of the combinational logic circuit of NOR gates given below?

(A) $\overline{Q + R}$

(B) $\overline{P + Q}$

(C) $\overline{P + R}$

(D) $\overline{P + Q + R}$

32.

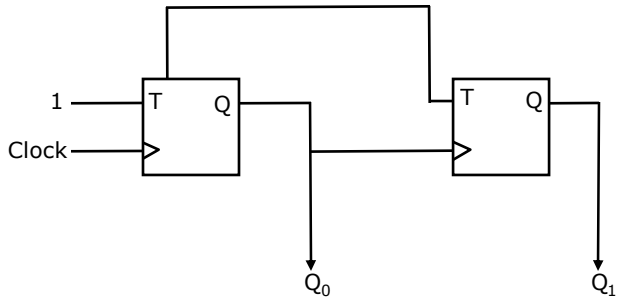

In the sequential circuit shown below, if the initial value of the output Q_1Q_0 is 00, what are the next four values of Q_1Q_0?

(A) 11,10,01,00

(B) 10,11,01,00

(C) 10,00,01,11

(D) 11,10,00,01

© All rights reserved by Gateforum Educational Services Pvt. Ltd. No part of this booklet may be reproduced or utilized in any form without the written permission. Discuss this question paper at www.gatementor.com.

33. A 5-stage pipelined processor has Instruction Fetch (IF), Instruction Decode (ID), Operand Fetch (OF), Perform Operation (PO) and Write Operand (WO) stages. The IF, ID, OF and WO stages take 1 clock cycle each for any instruction. The PO stage takes 1 clock cycle for ADD and SUB instructions, 3 clock cycles for MUL instruction, and 6 clock cycles for DIV instruction respectively. Operand forwarding is used in the pipeline. What is the number of clock cycles needed to execute the following sequence of instructions?

Instruction	Meaning of instruction
I_0 : MUL R_2, R_0, R_1	$R_2 \leftarrow R_0 * R_1$
I_1 : DIV R_5, R_3, R_4	$R_5 \leftarrow R_3 / R_4$
I_2 : ADD R_2, R_5, R_2	$R_2 \leftarrow R_5 + R_2$
I_3 : SUB R_5, R_2, R_6	$R_5 \leftarrow R_2 - R_6$

(A) 13 (B) 15 (C) 17 (D) 19

34. The weight of a sequence $a_0, a_1, \ldots, a_{n-1}$ of real numbers is defined as $a_0 + a_1/2 + \ldots + a_{n-1}/2^{n-1}$. A subsequence of a sequence is obtained by deleting some elements from the sequence, keeping the order of the remaining elements the same. Let X denote the maximum possible weight of a subsequence of $a_0, a_1, \ldots, a_{n-1}$. Then X is equal to

(A) $\max(Y, a_0 + Y)$ (B) $\max(Y, a_0 + Y/2)$ (C) $\max(Y, a_0 + 2Y)$ (D) $a_0 + Y/2$

GATEFORUM Engineering Success

35. What is the value printed by the following C program?

```
#include < stdio.h >
int f(int * a, int n)
{
    if (n <= 0)return 0;
    else if(*a % 2 = = 0) return * a + f(a + 1, n - 1);
    else return * a - f(a + 1, n - 1);
}
int main ( )
{
    int a[ ] = {12, 7, 13, 4, 11, 6};
    printf("%d", f(a, 6));
    return 0;
}
```

(A) -9 (B) 5 (C) 15 (D) 19

36. The following C function takes a simply-linked list as input argument. It modifies the list by moving the last element to the front of the list and returns the modified list. Some part of the code is left blank.

© All rights reserved by Gateforum Educational Services Pvt. Ltd. No part of this booklet may be reproduced or utilized in any form without the written permission. Discuss this question paper at www.gatementor.com.

```
typedef struct node {
        int value;
        struct node *next;
}     Node;
Node *move_to_front(Node *head) {
      Node *p, *q;
      if ((head = = NULL:  || (head->next = = NULL)) return head;
      q = NULL; p = head;
      while (p-> next !=NULL)  {
            q=P;
            p=p->next;
}
_____________________________
return head;
}
```

Choose the correct alternative to replace the blank line.

(A) q = NULL; p->next = head; head = p;

(B) q->next = NULL; head = p; p->next = head;

(C) head = p; p->next = q; q->next = NULL;

(D) q->next = NULL; p->next = head; head = p;

37. The program below uses six temporary variables a, b, c, d, e, f.

$a = 1$
$b = 10$
$c = 20$
$d = a + b$
$e = c + d$
$f = c + e$
$b = c + e$
$e = b + f$
$d = 5 + e$
return $d + f$

Assuming that all operations take their operands from registers, what is the minimum number of registers needed to execute this program without spilling?

(A) 2 (B) 3 (C) 4 (D) 6

38. The grammar $S \rightarrow aSa|bS|c$ is

(A) LL(1) but not LR(1)
(B) LR(1) but not LR(1)
(C) Both LL(1) and LR(1)
(D) Neither LL(1) nor LR(1)

© All rights reserved by Gateforum Educational Services Pvt. Ltd. No part of this booklet may be reproduced or utilized in any form without the written permission. Discuss this question paper at www.gatementor.com.

39. Let $L = \{w \in (0+1)^* \mid w \text{ has even number of 1s}\}$, i.e. L is the set of all bit strings with even number of 1s. Which one of the regular expressions below represents L?

(A) $(0^*10^*1)^*$
(B) $0^*(10^*10^*)^*$
(C) $0^*(10^*1^*)^*0^*$
(D) $0^*1(10^*1)^*10^*$

40. Consider the languages $L1 = \{0^i1^j \mid i \neq j\}$. $L2 = \{0^i1^j \mid i = j\}$. $L3 = \{0^i1^j \mid i = 2j+1\}$. $L4 = \{0^i1^j \mid i \neq 2j\}$. Which one of the following statements is true?

(A) Only L2 is context free
(B) Only L2 and L3 are context free
(C) Only L1 and L2 are context free
(D) All are context free

41. Let w be any string of length n in {0, 1}*. Let L be the set of all substrings of w. What is the minimum number of states in a non-deterministic finite automaton that accepts L?

(A) n-1
(B) n
(C) n+1
(D) 2^{n-1}

42. Consider the following schedule for transactions T1, T2 and T3:

T1	T2	T3
Read(X)		
	Read(Y)	
		Read(Y)
	Write(Y)	
Write(X)		
		Write(X)
	Read(X)	
	Write(X)	

Which one of the schedules below is the correct serialization of the above?

(A) $T1 \rightarrow T3 \rightarrow T2$
(B) $T2 \rightarrow T1 \rightarrow T3$
(C) $T2 \rightarrow T3 \rightarrow T1$
(D) $T3 \rightarrow T1 \rightarrow T2$

43. The following functional dependencies hold for relations R(A, B, C) and S(B, D, E)

$B \rightarrow A$,
$A \rightarrow C$

The relation R contains 200tuples and the relation S contains 100tuples. What is the maximum number of tuples possible in the natural join $R \bowtie S$?

(A) 100
(B) 200
(C) 300
(D) 2000

© All rights reserved by Gateforum Educational Services Pvt. Ltd. No part of this booklet may be reproduced or utilized in any form without the written permission. Discuss this question paper at www.gatementor.com.

44. The following program is to be tested for statement coverage:

```
begin
    if (a = = b)  {S1;  exit;}
    else if (c = = d)   {S2;}
          else {S3; exit;}
    S4;
end
```

The test cases T1, T2, T3 and T4 given below are expressed in terms of the properties satisfied by the values of variables a, b, c and d. The exact values are not given.

T1 : a, b, c and d are all equal

T2 : a, b, c and d are all distinct

T3 : a=b and c !=d

T4 : a !=b and c=d

Which of the test suites given below ensures coverage of statements S1, S2, S3 and S4?

(A) T1, T2, T3 (B) T2, T4 (C) T3, T4 (D) T1, T2, T4

45. The following program consists of 3 concurrent processes and 3 binary semaphores. The semaphores are initialized as S0=1, S1=0, S2=0.

Process P0	Process P1	Process P2

while (true) {
wait (S0);
print '0'
release (S1);
release (S2);
}
	wait (S1);
	Release (S0);
		wait (S2);
		release (S0);

How many times will process P0 print '0'?

(A) At least twice (B) Exactly twice (C) Exactly thrice (D) Exactly once

46. A system has n resources $R_0,\ldots,R_{n-1}$, and k processes $P_{0,\ldots}..P_{k-1}$. The implementation of the resource request logic of each process P_i. is as follows:

```
if (i% 2==0) {
    if (i<n) request R_i;
    if (i+2<n)request R_{i+2};
}
else {
    if (i<n) request R_{n-i};
    if (i+2<n)request R_{n-i-2};
}
```

In which one of the following situations is a deadlock possible?

(A) $n = 40, k = 26$ (B) $n = 21, k = 12$ (C) $n = 20, k = 10$ (D) $n = 41, k = 19$

© All rights reserved by Gateforum Educational Services Pvt. Ltd. No part of this booklet may be reproduced or utilized in any form without the written permission. Discuss this question paper at www.gatementor.com.

47. Suppose computers A and B have IP addresses 10.105.1.113 and 10.105.1.91 respectively and they both use the same net mask N. Which of the values of N given below should not be used if A and B should belong to the same network?

(A) 255.255.255.0 (B) 255.255.255.128

(C) 255.255.255.192 (D) 255.255.255.224

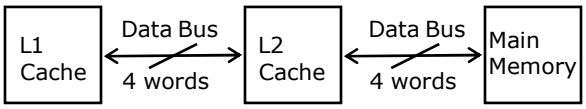

Common Data Questions: 48 & 49

A computer system has an L1 cache, an L2 cache, and a main memory unit connected as shown below. The block size in L1 cache is 4 words. The block size in L2 cache is 16 words. The memory access times are 2 nanoseconds. 20 nanoseconds and 200 nanoseconds for L1 cache, L2 cache and main memory unit respectively.

48. When there is a miss in L1 cache and a hit in L2 cache, a block is transferred from L2 cache to L1 cache. What is the time taken for this transfer?

(A) 2 nanoseconds (B) 20 nanoseconds

(C) 22 nanoseconds (D) 88 nanoseconds

49. When there is a miss in both L1 cache and L2 cache, first a block is transferred from main memory to L2 cache, and then a block is transferred from L2 cache to L1 cache. What is the total time taken for these transfers?

(A) 222 nanoseconds (B) 888 nanoseconds

(C) 902 nanoseconds (D) 968 nanoseconds

Common Data Questions: 50 & 51

Consider a complete undirected graph with vertex set {0, 1, 2, 3, 4}. Entry W_{ij} in the matrix W below is the weight of the edge {i, j}.

$$W = \begin{pmatrix} 0 & 1 & 8 & 1 & 4 \\ 1 & 0 & 12 & 4 & 9 \\ 8 & 12 & 0 & 7 & 3 \\ 1 & 4 & 7 & 0 & 2 \\ 4 & 9 & 3 & 2 & 0 \end{pmatrix}$$

50. What is the minimum possible weight of a spanning tree T in this graph such that vertex 0 is a leaf node in the tree T?

(A) 7 (B) 8 (C) 9 (D) 10

51. What is the minimum possible weight of a path P from vertex 1 to vertex 2 in this graph such that P contains at most 3 edges?

(A) 7 (B) 8 (C) 9 (D) 10

© All rights reserved by Gateforum Educational Services Pvt. Ltd. No part of this booklet may be reproduced or utilized in any form without the written permission. Discuss this question paper at www.gatementor.com.

Linked Answer Questions: Q.52 to Q.55 Carry Two Marks Each

Statement for Linked Answer Questions: 52 & 53

A hash table of length 10 uses open addressing with hash function h(k)=k mod 10, and linear probing. After inserting 6 values into an empty hash table, the table is as shown below

0	
1	
2	42
3	23
4	34
5	52
6	46
7	33
8	
9	

52. Which one of the following choices gives a possible order in which the key values could have been inserted in the table?

(A) 46, 42, 34, 52, 23, 33 (B) 34, 42, 23, 52, 33, 46

(C) 46, 34, 42, 23, 52, 33 (D) 42, 46, 33, 23, 34, 52

53. How many different insertion sequences of the key values using the same hash function and linear probing will result in the hash table shown above?

(A) 10 (B) 20 (C) 30 (D) 40

GATEFORUM Engineering Success

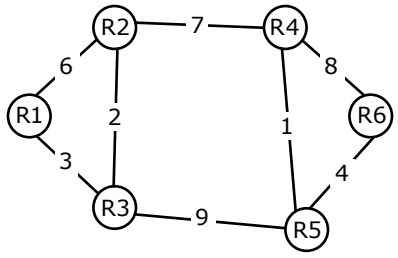

Statement for Linked Answer Questions: 54 & 55

Consider a network with 6 routers R1 to R6 connected with links having weights as shown in the following diagram

54. All the routers use the distance vector based routing algorithm to update their routing tables. Each router starts with its routing table initialized to contain an entry for each neighbour with the weight of the respective connecting link. After all the routing tables stabilize, how many links in the network will never be used for carrying any data?

(A) 4 (B) 3 (C) 2 (D) 1

© All rights reserved by Gateforum Educational Services Pvt. Ltd. No part of this booklet may be reproduced or utilized in any form without the written permission. Discuss this question paper at www.gatementor.com.

55. Suppose the weights of all unused links in the previous question are changed to 2 and the distance vector algorithm is used again until all routing tables stabilize. How many links will now remain unused?

(A) 0 (B) 1 (C) 2 (D) 3

Q. No. 56 – 60 Carry One Mark Each

56. Choose the most appropriate word from the options given below to the complete the following sentence:

His rather casual remarks on politics _____ his lack of seriousness about the subject.

(A) masked (B) belied (C) betrayed (D) suppressed

57. Which of the following options is closest in meaning to the word Circuitous.

(A) cyclic (B) indirect (C) confusing (D) crooked

58. Choose the most appropriate word from the options given below to complete the following sentence:

If we manage to _____ our natural resources, we would leave a better planet for our children.

(A) uphold (B) restrain (C) cherish (D) conserve

59. 25 persons are in a room. 15 of them play hockey, 17 of them play football and 10 of them play both hockey and football. Then the number of persons playing neither hockey nor football is:

(A) 2 (B) 17 (C) 13 (D) 3

60. The question below consists of a pair of related words followed by four pairs of words. Select the pair that best expresses the relation in the original pair.

Unemployed: Worker

(A) fallow: land (B) unaware: sleeper (C) wit: jester (D) renovated:house

Q. No. 61 – 65 Carry Two Marks Each

61. If 137+276=435 how much is 731+672?

(A) 534 (B) 1403 (C) 1623 (D) 1513

62. Hari (H), Gita (G), Irfan (I) and Saira (S) are siblings (i.e. brothers and sisters). All were born on 1st january. The age difference between any two successive siblings (that is born one after another) is less than 3 years. Given the following facts:

i. Hari's age + Gita's age > Irfan's age + Saira's age

ii. The age difference between Gita and Saira is 1 year. However Gita is not the oldest and Saira is not the youngest.

iii. There are no twins.

© All rights reserved by Gateforum Educational Services Pvt. Ltd. No part of this booklet may be reproduced or utilized in any form without the written permission. Discuss this question paper at www.gatementor.com.

In what order were they born (oldest first)?

(A) HSIG (B) SGHI (C) IGSH (D) IHSG

64. 5 skilled workers can build a wall in 20days: 8 semi-skilled workers can build a wall in 25 days; 10 unskilled workers can build a wall in 30days. If a team has 2 skilled, 6 semi-skilled and 5 unskilled workers, how long will it take to build the wall?

(A) 20 (B) 18 (C) 16 (D) 15

63. Modern warfare has changed from large scale clashes of armies to suppression of civilian populations. Chemical agents that do their work silently appear to be suited to such warfare; and regretfully, there exist people in military establishments who think that chemical agents are useful tools for their cause.

Which of the following statements best sums up the meaning of the above passage:

(A) Modern warfare has resulted in civil strife.

(B) Chemical agents are useful in modern warfare.

(C) Use of chemical agents in warfare would be undesirable

(D) People in military establishments like to use chemical agents in war.

65. Given digits 2,2,3,3,4,4,4,4 how many distinct 4 digit numbers greater than 3000 can be formed?

(A) 50 (B) 51 (C) 52 (D) 54

GATEFORUM Engineering Success

© All rights reserved by Gateforum Educational Services Pvt. Ltd. No part of this booklet may be reproduced or utilized in any form without the written permission. Discuss this question paper at www.gatementor.com.